Question Bank TI.5a

Draw hands on the clock faces to show these times.

4 o'clock 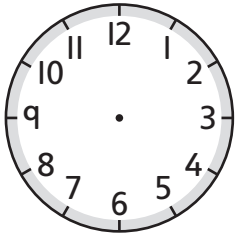	9 o'clock 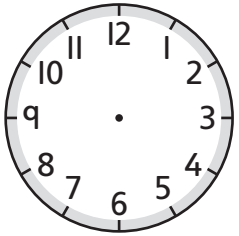
3 o'clock 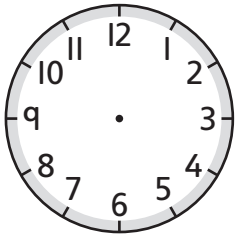	Half past 2 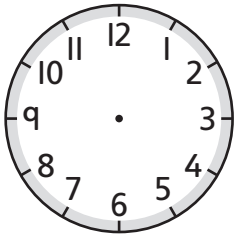
Half past 5 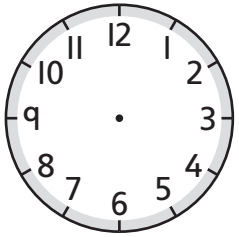	Half past 11 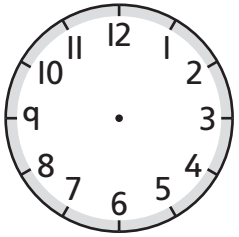

I think **My teacher thinks**

Heinemann Active Maths First Level Assessment © Pearson Education Limited 2012

Question Bank TI.5a

Match each digital clock to the time it shows.

6:00	3 o'clock
7:30	11 o'clock
9:00	Half past 7
11:00	9 o'clock
6:30	6 o'clock
3:00	Half past 6

I think **My teacher thinks**

Heinemann Active Maths First Level Assessment © Pearson Education Limited 2012