Question Bank T2.3

Write the matching 12-hour times on the analogue and digital clocks.

Twenty past five : :	Quarter to nine : :	Half past ten : :
Twenty to eight : :	27 minutes past four : :	Twenty-five to twelve : :

I think **My teacher thinks**

Heinemann Active Maths Second Level Assessment © Pearson Education Limited 2012

Question Bank T2.4

Write the time on the digital clock in 24-hour format.

: Six thirty pm	: Half past 9 in the morning
: Twenty past four in the afternoon	: Quarter to 9 in the evening
: Ten past midnight	: Twenty-five to 8 am

I think **My teacher thinks**

Heinemann Active Maths Second Level Assessment © Pearson Education Limited 2012