Name .....

Change

Molly, Sanjiv and Kezia each want to buy one thing. Help them work out the change they would get for each item.

1.

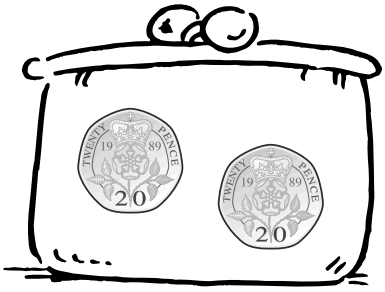

Molly

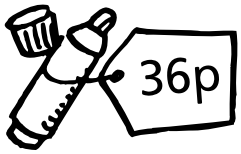

p

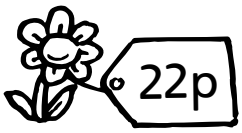

p

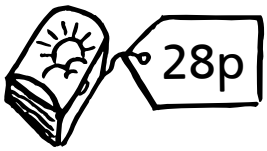

p

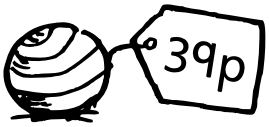

p

2. Which item gives Molly the most change? .....

3.

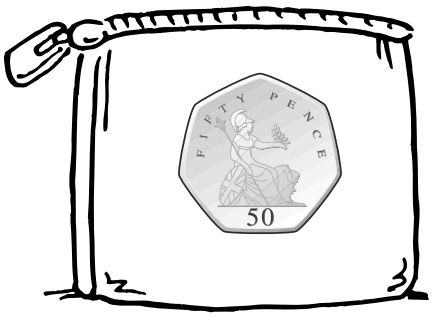

Sanjiv

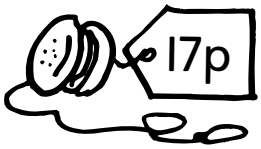

p

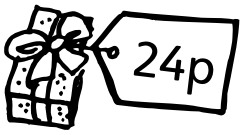

p

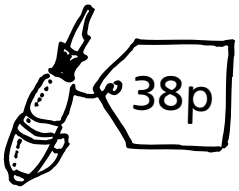

p

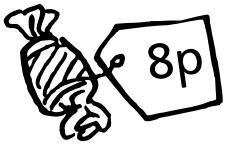

p

4. Which item gives Sanjiv the most change? .....

5.

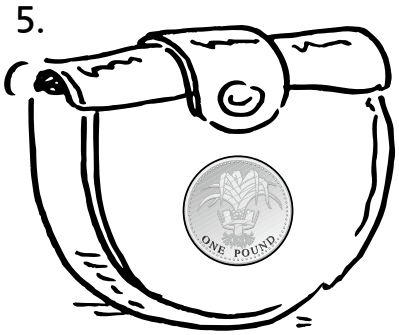

Kezia

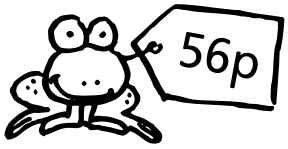

p

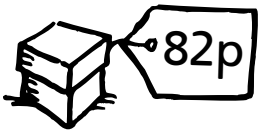

p

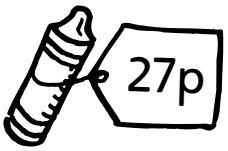

p

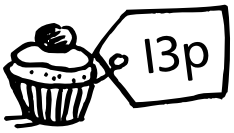

p

6. Which item gives Kezia the most change? .....

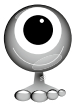

I can work out change

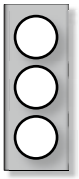

Heinemann Active Maths First Level Beyond Number PPM © Pearson Education Limited 2011