Name .....

Money problems

Write how much Jasmine pays in each shop.

1.

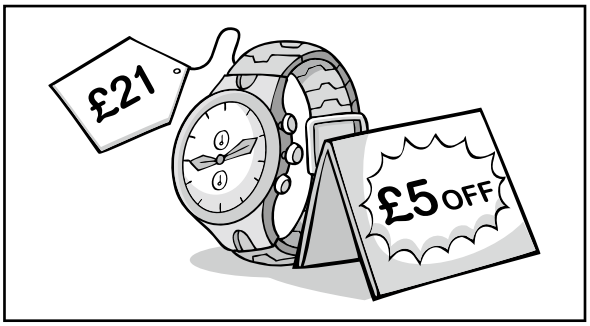

Jasmine buys this watch

21 – 5 = £16

2.

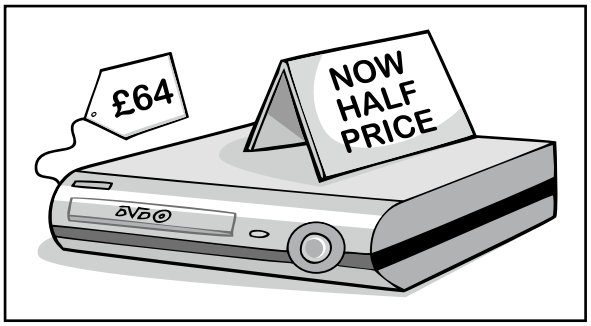

She buys this DVD player

3.

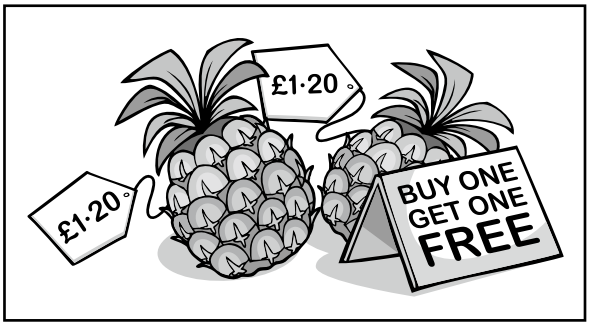

She buys two pineapples

4.

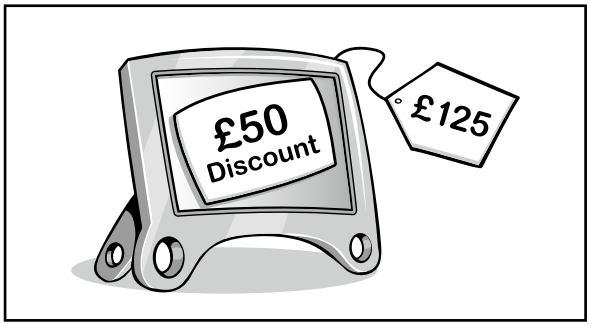

Jasmine buys this monitor

5.

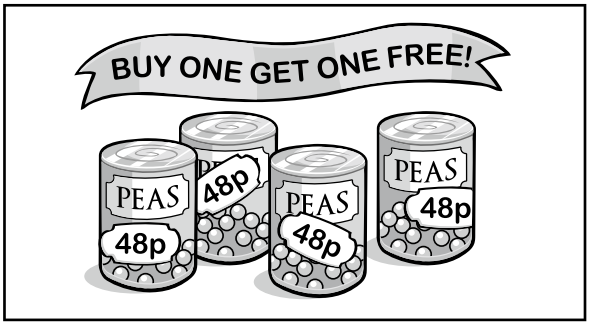

Jasmine buys four tins

6.

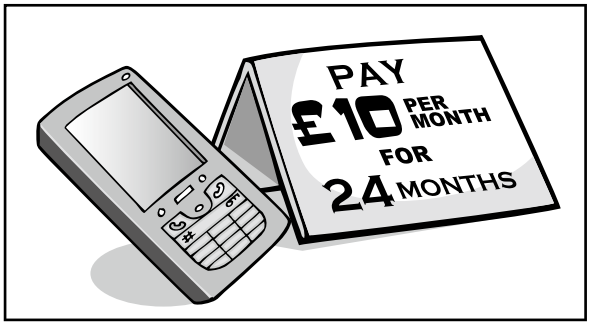

She buys this mobile

7. How much does Jasmine pay altogether for all of the items?

I can solve money problems

Money and finance: Applying and using

Heinemann Active Maths First Level Beyond Number PPM © Pearson Education Limited 2011