Name .....

Paying

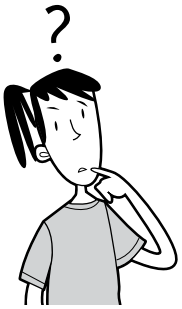

Jo has money in a bank account but no cash in her purse.
Complete the diagrams to show how she could pay each time.
Make each one different and draw more boxes if you need to.

1.

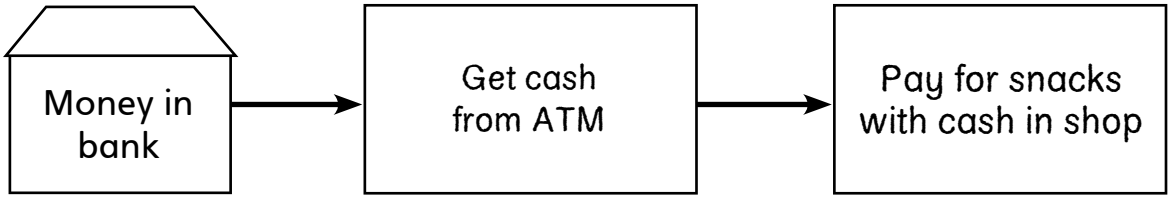

Buying snacks in a shop.

2.

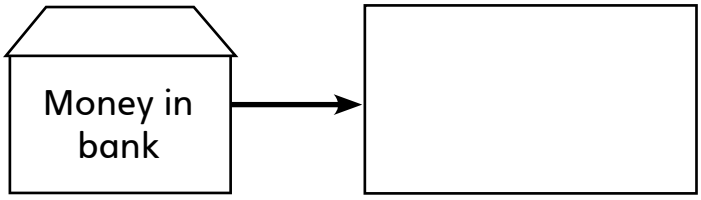

Food shopping in the supermarket.

3.

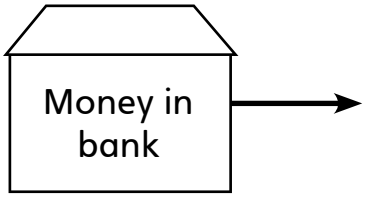

Sending money as a gift through the post.

4.

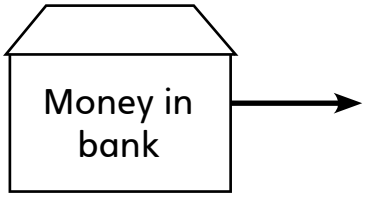

Buying a computer online.

5. Paying the electricity bill.

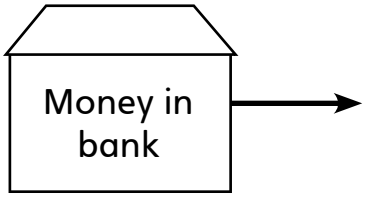

Compare your answers with your partner's.

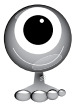

I can choose different ways of paying for things

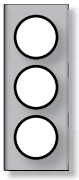

Heinemann Active Maths Second Level Beyond Number PPM © Pearson Education Limited 2011