Name .....

Fifths to tenths

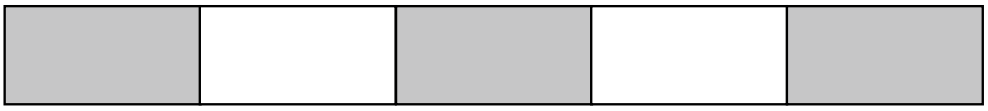

one whole divided into fifths

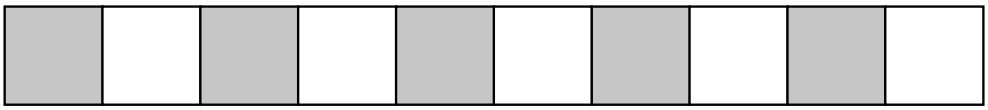

one whole divided into tenths

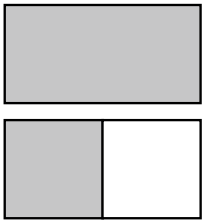

$\frac{1}{5}$ is the same as $\frac{2}{10}$

Colour the shapes to show that $\frac{1}{5}$ is the same as $\frac{2}{10}$.

1.

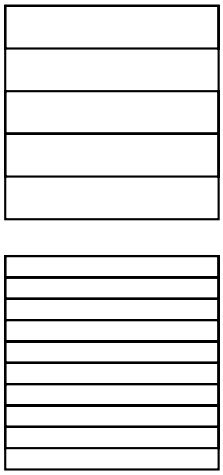

2.

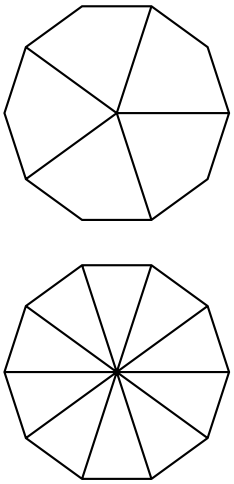

3.

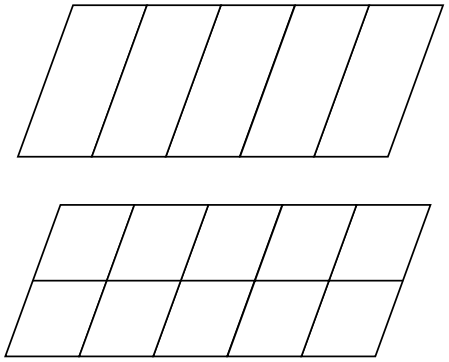

4.

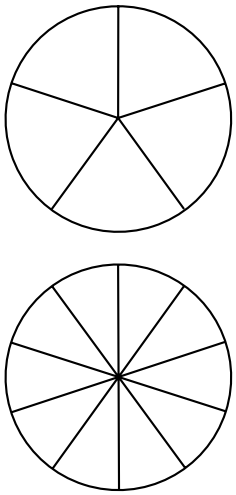

5.

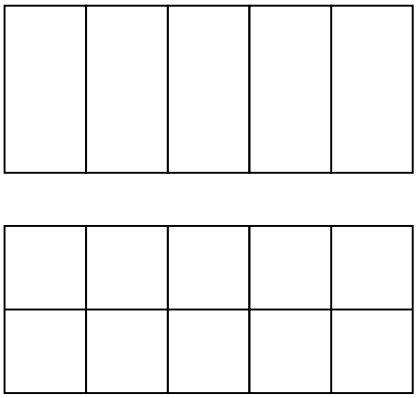

6.

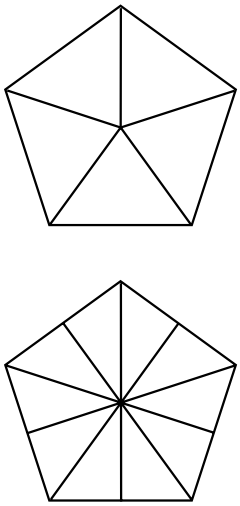

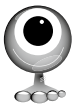

I can show that one fifth is the same as two tenths

Heinemann Active Maths First Level Exploring Number PPM © Pearson Education Limited 2010