Primary Practice Questions

Corbettmaths

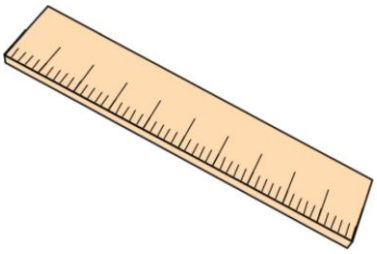

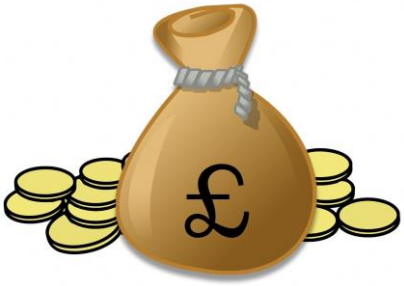

Money

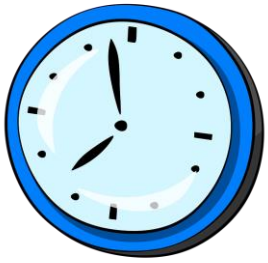

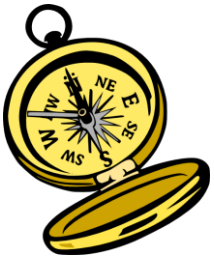

Tips

- Read each question carefully
- Attempt every question.
- Check your answers seem right.
- Always show your workings

Recap

Remember

- There are daily questions found at
  www.corbettmathsprimary.com/5-a-day/

© Corbettmaths 2018

1.

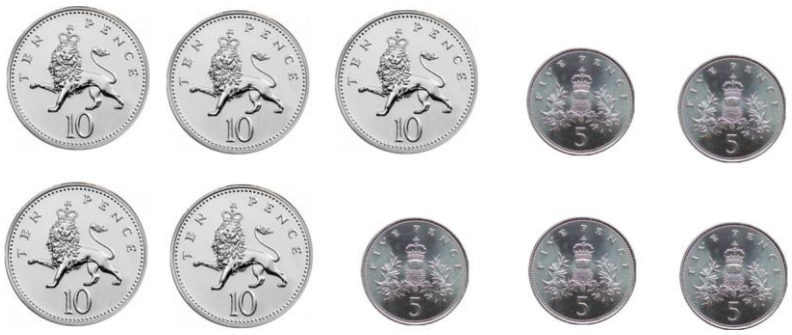

Natalie has these coins.

How much money does Natalie have?

---

2. Tilly has £61

Georgina has £14 less than Tilly

How much money do they have in total?

© Corbettmaths 2018

3.

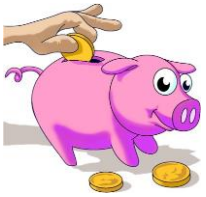

Lauren puts nine 20p pieces into her piggy bank.

Her mum puts seven 50p pieces into the piggy bank.
Her dad puts six 5p pieces into the piggy bank.

How much money is in the piggy bank?

4.

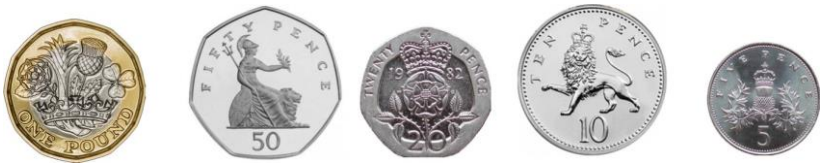

Edward buys a sandwich in a shop.

He pays with a £5 note and receives these coins in his change

How much was the sandwich?

© Corbettmaths 2018

5. Daniel and Ben share these coins so that they each have the **same** amount of money.

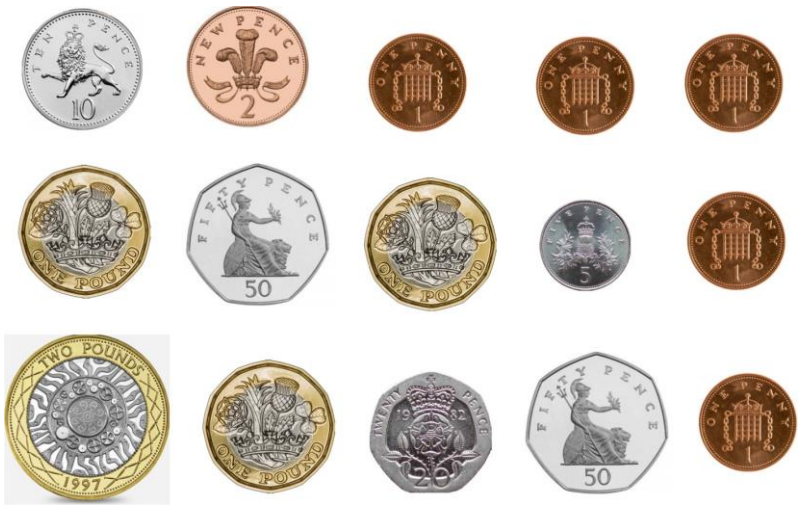

Daniel chooses his coins first.
Ben takes the rest of the coins.

Which coins could Daniel choose?

……

Which coins would be left for Ben?

……

© Corbettmaths 2018

6. Henry has **£4**

He buys **3** packets of crisps costing **70p** each.

How much money does he have left?

7.

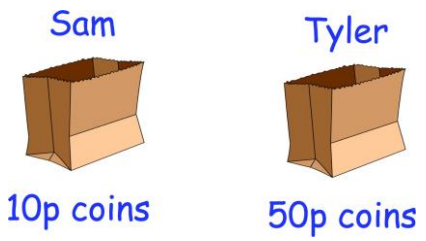

Sam has a bag of 10p coins.
Tyler has a bag of 50p coins.

Both bags have the same amount of money inside.

There are **forty** 10p coins in Sam's bag.

How many 50p coins are there in Tyler's bag?

© Corbettmaths 2018

8. Sophie saved 50p every day in September

How much money did she save in total?

9.

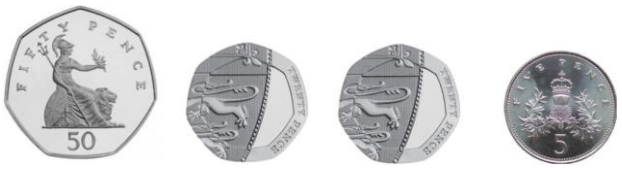

Jaymin buys three ice creams.

He pays with a £5 note and here is his change

Work out the cost of one ice cream

© Corbettmaths 2018

10. Hannah has 10p
Erin has 64p

How much money should Erin give Hannah so that they have the **same amount of money**?

11.

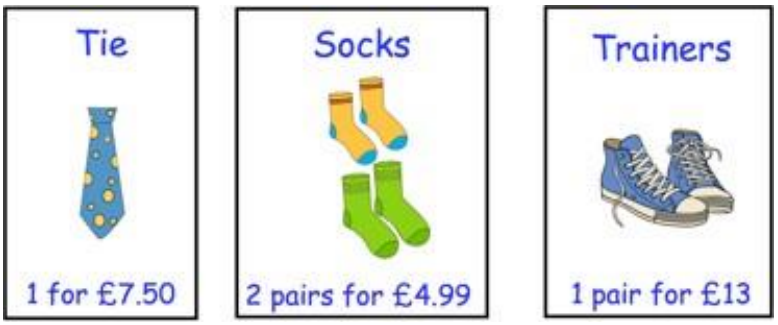

Nicole buys a tie and 2 pairs of socks.

She pays with a £20 note.

How much change does she get?

© Corbettmaths 2018

12. Emma and Tom each buy a toy.

Emma's toy cost £14

Tom pays with a £10 note and gets £4.25 change.

How much more does Emma's toy cost than Tom's toy?

---

13. Sarah has the same number of 2p coins as 5p coins.

Sarah has £2.10 in 2p coins.

How much money does Sarah have in total?

© Corbettmaths 2018

14. Raheem is putting 50p coins into bags.

Each bag holds 20 coins

He has 645 coins

How many bags can Raheem fill?

---

15. Magnus has five coins

Three of the coins add up to £1.40
Three of the coins add up to £2.40

All five coins add up to £3.60

What coins does Magnus have?

© Corbettmaths 2018

16. Sophie has £2.12
Orla has 84p

How much money should Sophie give Orla so that they have the **same amount of money**?

17. Cafe Red sells 3 sandwiches for £5.25

Sandwich World sells 4 sandwiches for £7.08

Which shop is better value for money?

© Corbettmaths 2018

18. Jack buys three pens.

He pays with a £20 note.

His change is £13.49

How much would **two** pens cost?

© Corbettmaths 2018