 Name .....

Half squares

Write the area of each shape.

1.

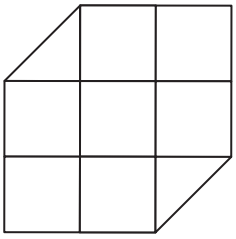

_____ squares

2.

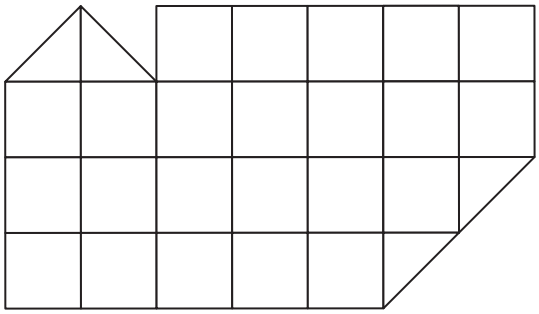

_____ squares

3.

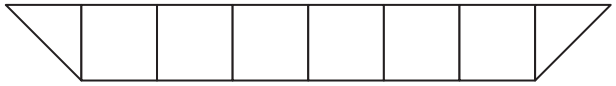

_____ squares

4.

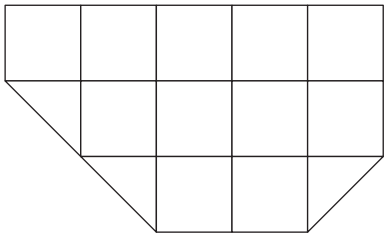

_____ squares

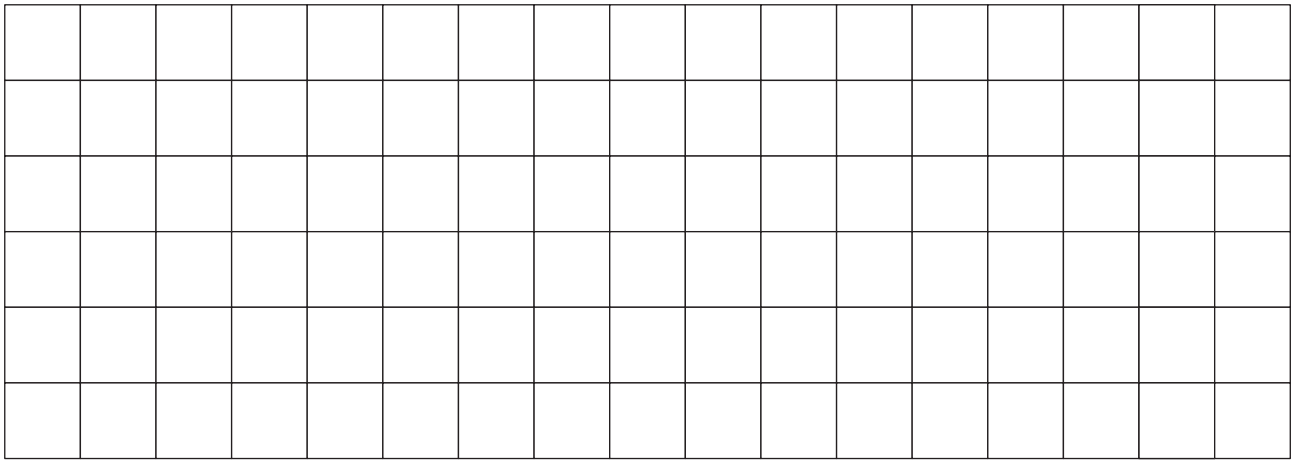

Use the grid to draw three different shapes that each have an area of nine squares.

Remember that you can use half squares.

I can find the area of a shape by counting squares

Measure: Understanding and explaining

Heinemann Active Maths First Level PPM © Pearson Education Limited 2019