Primary Practice Questions

Corbettmaths

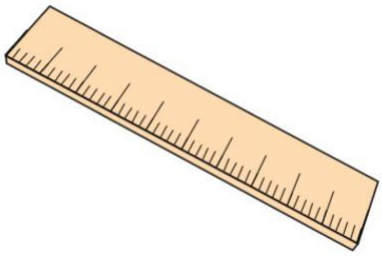

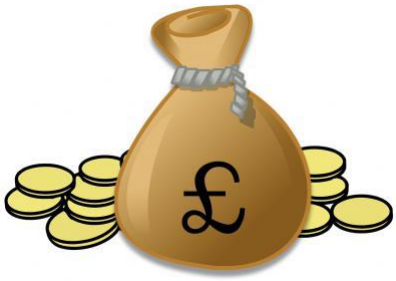

Time

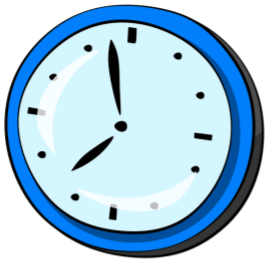

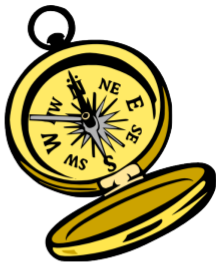

Tips

- Read each question carefully
- Attempt every question.
- Check your answers seem right.
- Always show your workings

Recap

Remember

- There are daily questions found at
  www.corbettmathsprimary.com/5-a-day/

© Corbettmaths 2018

1.

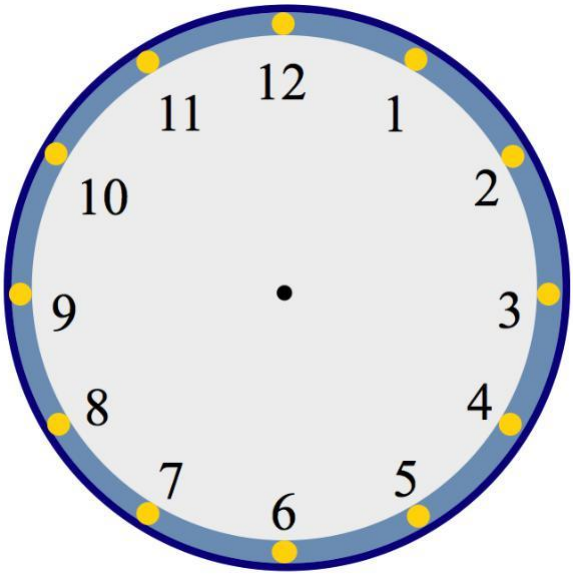

Show the time **twenty to six** on the clock

2.

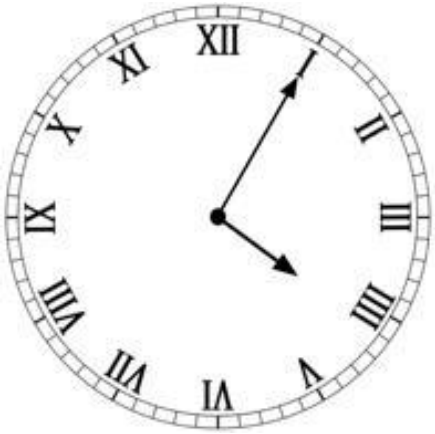

What time is shown on the clock?

[ ] minutes past [ ]

© Corbettmaths 2018

3. A television programme begins at 7:30pm

The television programme ends at 8:15pm

How long did the television programme last?

---

4. How many seconds are in one minute?

How many minutes are in one hour?

How many hours are there in one day?

© Corbettmaths 2018

How many days are there in one week?

How many days are there in August?

How many months are in one year?

How many days are there in a year? (not a leap year)

How many days are there in a leap year?

© Corbettmaths 2018

How many years are in a decade?

How many years are in a century?

5.

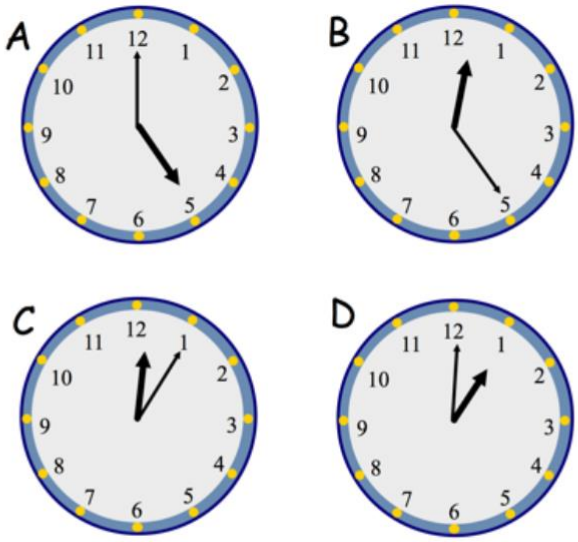

Which clock shows **five past twelve**?

Which clock shows **five o'clock**?

© Corbettmaths 2018

6.

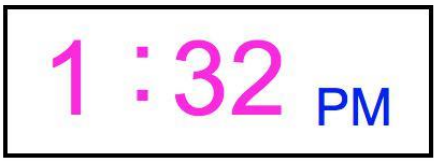

A clock shows this time

How long is it until 2pm?

7.

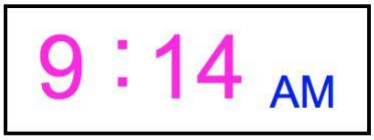

Chloe is late arriving at school.

She is meant to arrive at school at 8:45am

The clock shows the time she arrived.

How many minutes late is she?

© Corbettmaths 2018

8. Carlos does his French and English homework.

It takes him a total of **two hours**.

He spends **80** minutes doing his English homework.

How many **minutes** does he spend doing his French homework?

---

9. How many seconds are there in **five minutes**?

10.

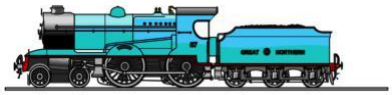

A train leaves Bath at 5:55pm

It takes 23 minutes to reach Bradford-on-Avon

What time does the train arrive in Bradford-on-Avon?

© Corbettmaths 2018

11.

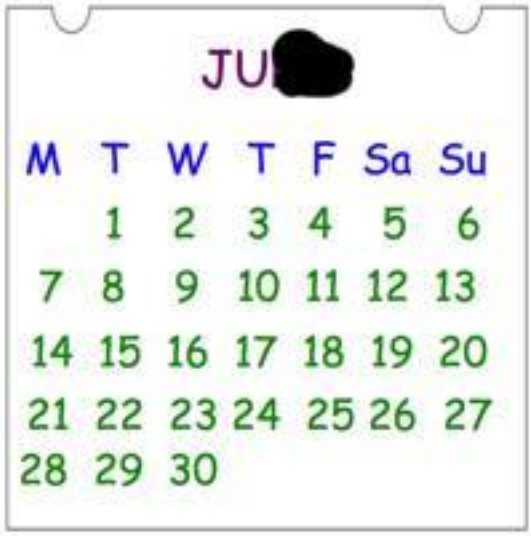

Lauren has split ink on her calendar

Which month is shown, June or July?

What day is the 17th ?

© Corbettmaths 2018

12.

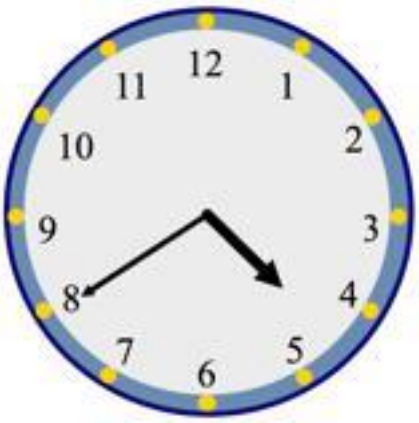

A clock shows this time twice a day

Circle the two digital clocks that show this time

20:40 08:40 04:40

16:40 17:40

---

13. In 1999, the 28th September was a

Tuesday. What day was the 3rd October?

© Corbettmaths 2018

14. What is 235 minutes in hours and minutes?

hours	minutes

---

15. Write these times in order, starting with the shortest

35 days 3 weeks 1 month 240 hours

shortest			longest

© Corbettmaths 2018

16. How many minutes are there in a day?

---

17. Dexter finished a puzzle in 44 minutes 19 seconds

Theresa finished 9 minutes 50 seconds **after** Dexter.

How long did Theresa take?

minutes seconds

Selina finished 6 minutes 27 seconds **before** Dexter.

How long did Selina take?

minutes seconds

© Corbettmaths 2018

18.

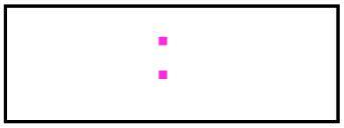

Connor's watch is 17 minutes **slow**

Joseph's watch is 5 minutes **fast**

The time on Joseph's watch is 19:01

What time is shown on Connor's watch?

© Corbettmaths 2018