Question Bank MI.4c

Ring the amount you think is the nearest for each container.

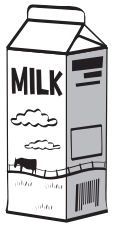	2 ml 200 ml 2 litres
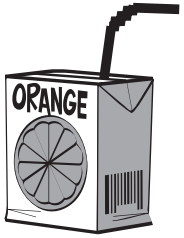	3 litres 250 ml 250 litres 3 ml
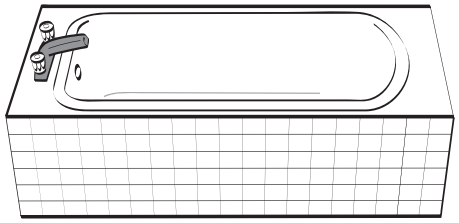	1 litre 80 litres 800 ml
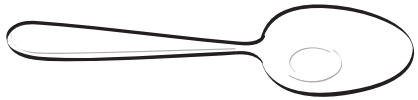	500 ml 5 litres 5 ml

I think **My teacher thinks**

Heinemann Active Maths First Level Assessment © Pearson Education Limited 2012

Question Bank MI.4d

This child has sorted the shapes by area.

Circle any in the wrong group.

Less than 10 cm^2

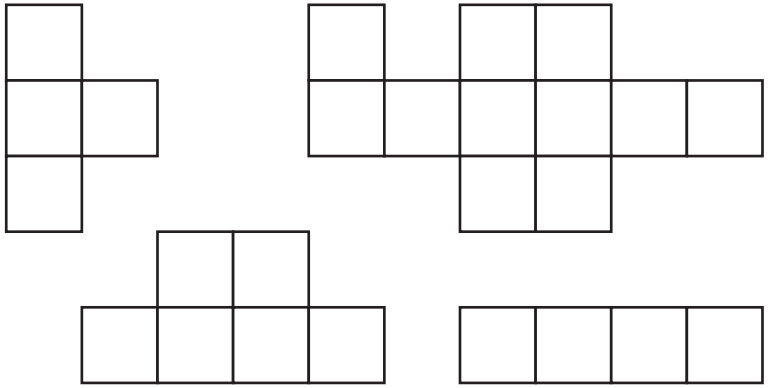

More than 10 cm^2

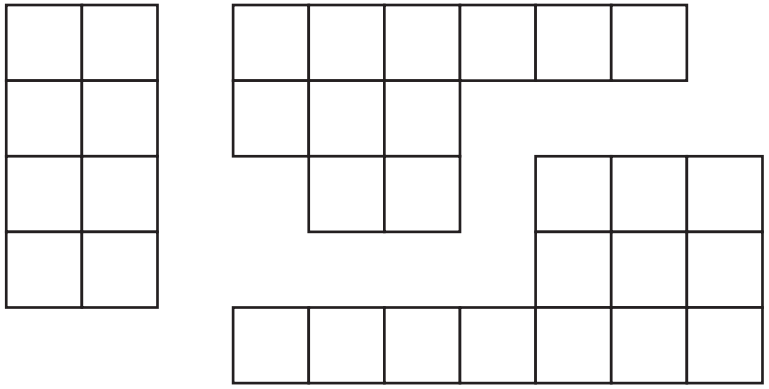

I think **My teacher thinks**

Heinemann Active Maths First Level Assessment © Pearson Education Limited 2012